Math 464 Section 2 Homework 3 Due Friday 9/20 @ 23:59

Name:_____

1. Exercise 2.7 from the text.

(a)

(b)

2. Exercise 2.11 from the text.

3. Exercise 2.13 from the text.

4. Exercise 2.14 from the text.

5. Exercise 2.30 from the text.

(a)

(b)

6. 2.53

(a)

(b)